ALIMENTATION D'UNE LED – DOCUMENT RÉPONSE

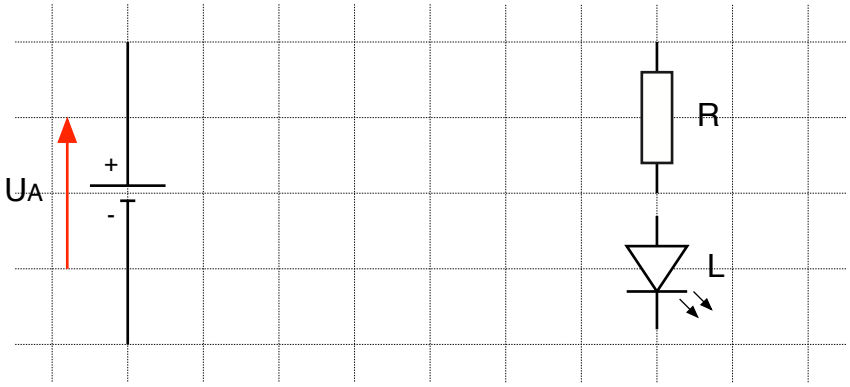

Question n°3 : Mesure de la résistance R

R = ...

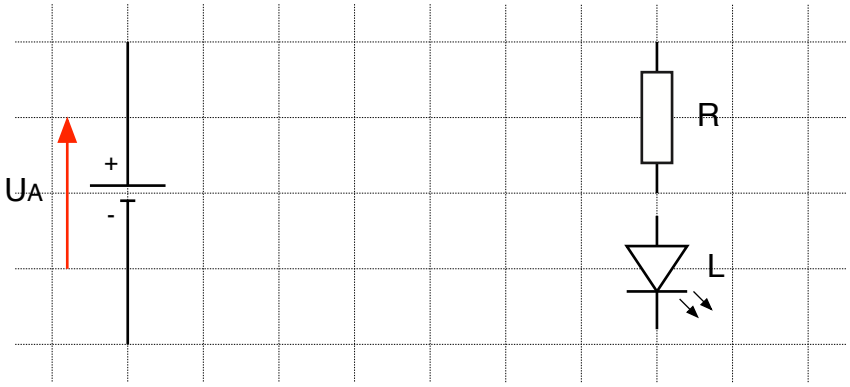

Question n°6 : Mesure de la tension U_R.

U_R = ...

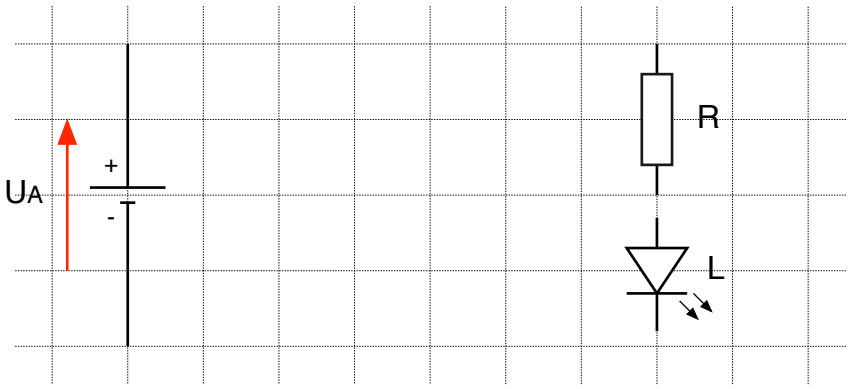

Question n°8 : Mesure du courant I_F.

I_F = ...